Rachunki mamy

Mama zrobiła zakupy w piekarni, sklepie mięsnym i warzywniaku. Policz, ile pieniędzy wydała w każdym sklepie. Ile w sumie wydała na wszystkie zakupy?

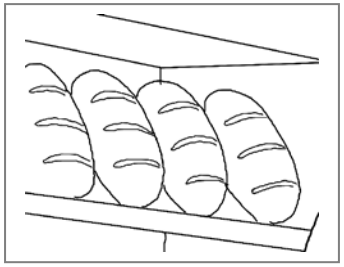

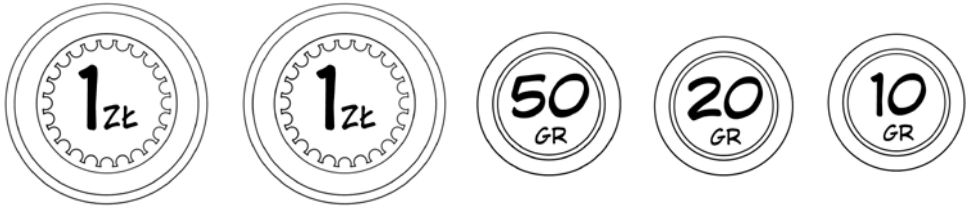

SUMA

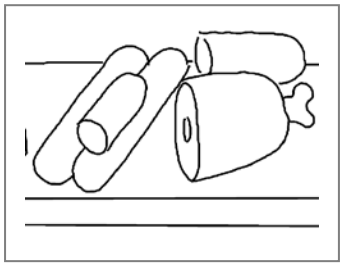

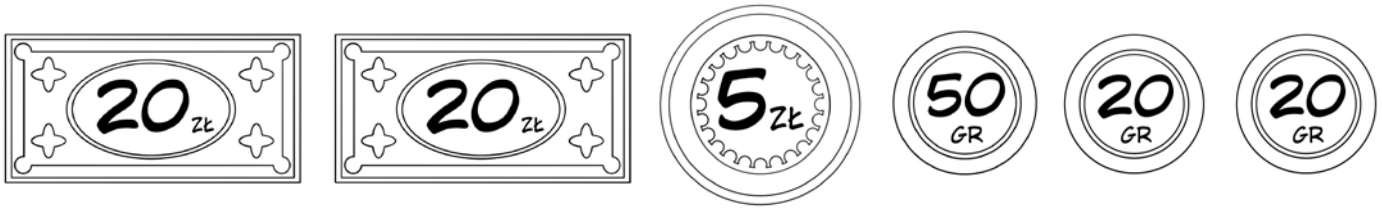

SUMA

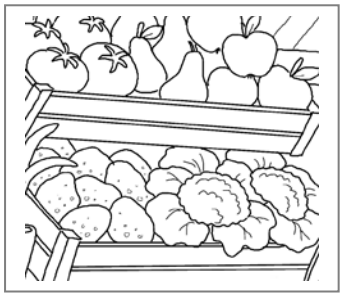

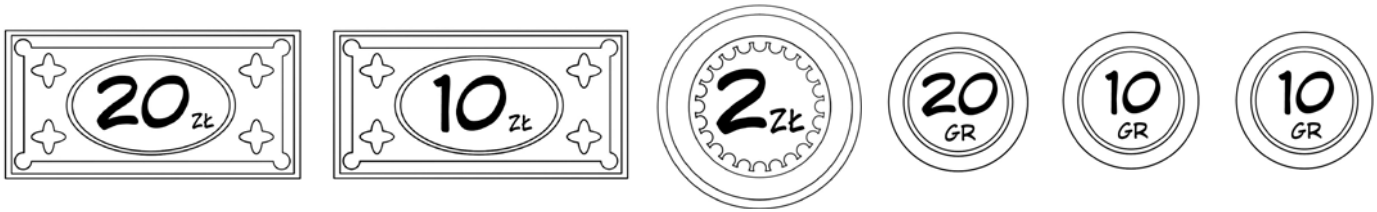

SUMA

RAZEM:

Copyright©SuperKid.pl